imię i nazwisko

A
Grupa

1. Oblicz dowolnym sposobem i wpisz wyniki.

39 + 4 = ☐☐ 46 + 5 = ☐☐ 63 + 8 = ☐☐ 84 + 7 = ☐☐

32 – 3 = ☐☐ 43 – 5 = ☐☐ 67 – 8 = ☐☐ 94 – 9 = ☐☐

2.

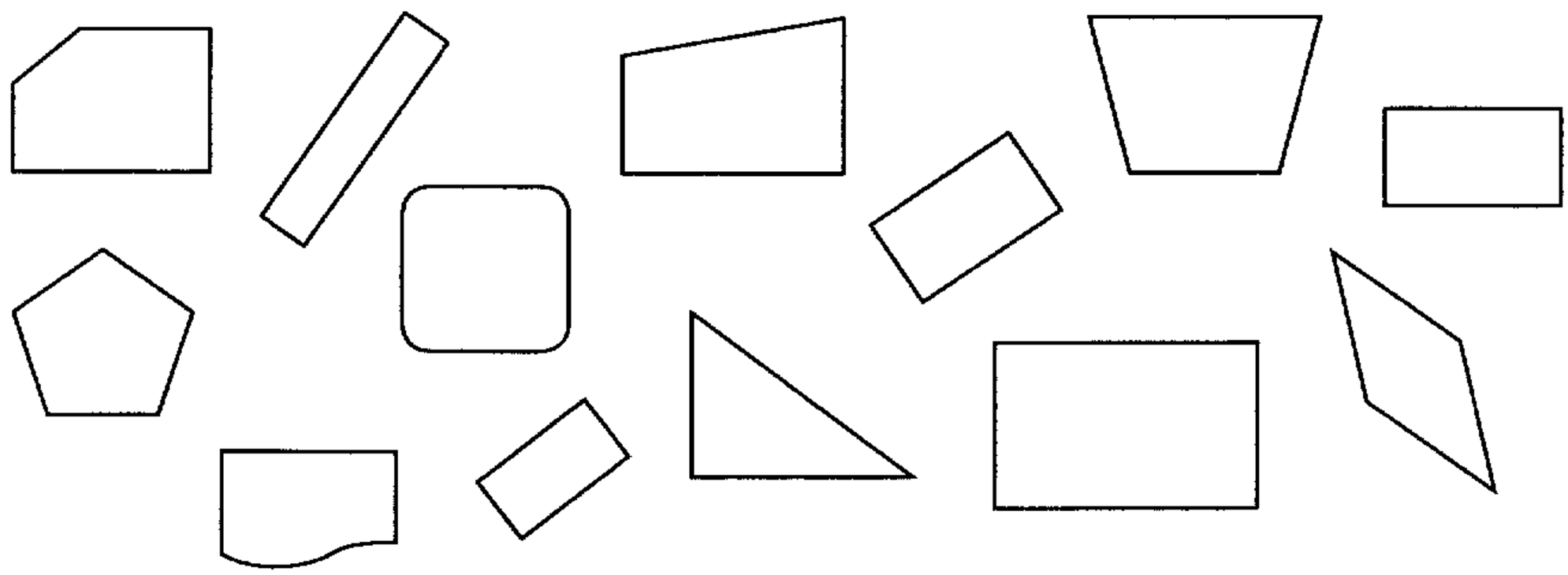

Pokoloruj tylko prostokąty.

3.

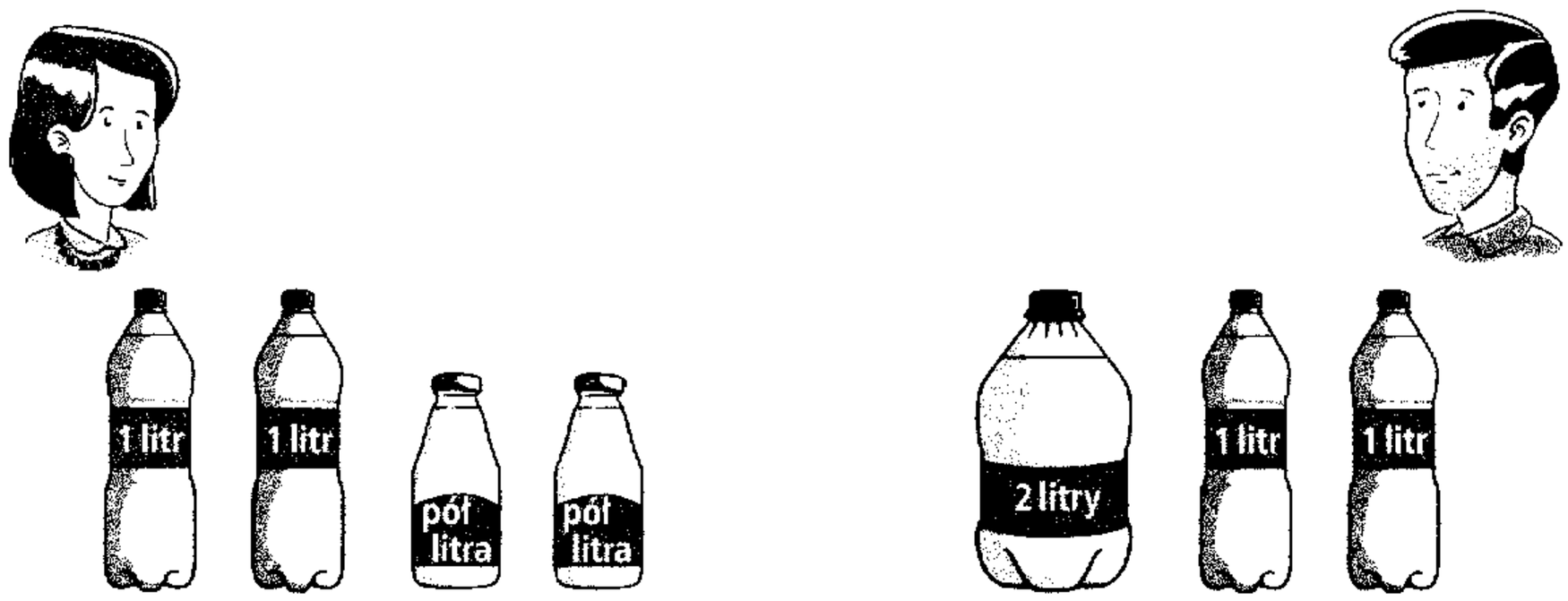

Rozwiąż zadanie i uzupełnij odpowiedź.

Przyjrzyj się obrazkom i oblicz, ile litrów wody ma mama, a ile – tata. Kto ma więcej litrów wody?

Odp.: Więcej litrów wody ma ☐☐☐☐☐☐☐☐.

AUTORKA: Danuta Grabowska
ILUSTRACJE: Wojciech Górski